Square Worksheet

Name_____

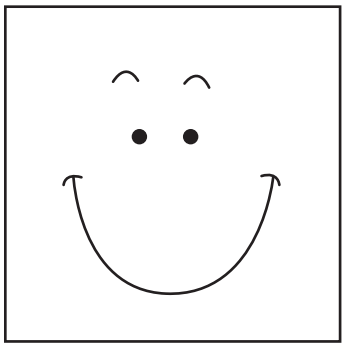

square

Fill in the correct number below.

A square has _____ sides.

A square has _____ corners.

A square has equal sizes.

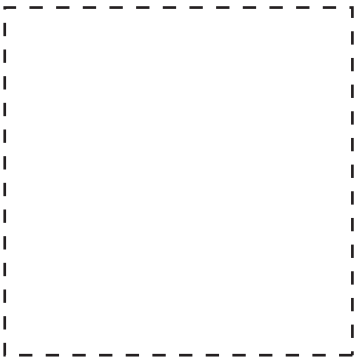

Let's trace the square!

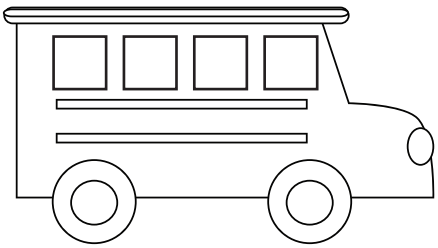

Find the squares and color them.
How many squares do you see?
Write the number below.

_____ squares

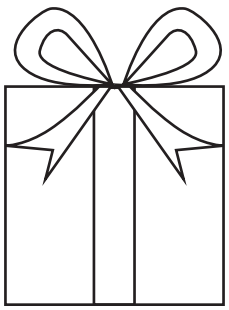

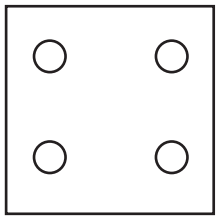

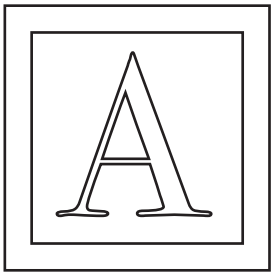

Squares are hiding in the images. Find and color the squares!