KindergartenWorksheets.net
www.kindergartenworksheets.net

Solid, Liquid, or Gas?

Name_____

Each row shows a different state of matter. Cut and paste the labels and images inside the correct boxes to complete each row.

paste label	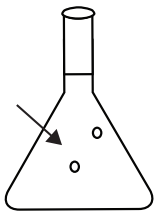	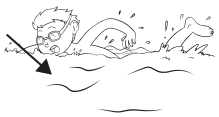	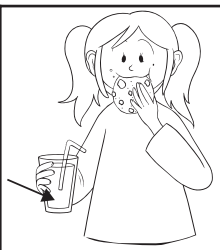	paste image

paste label	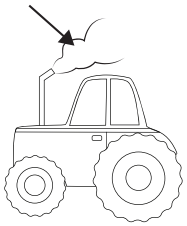	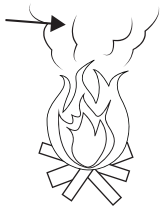	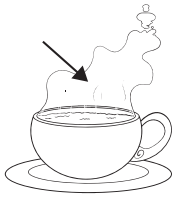	paste image

paste label	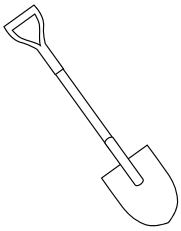	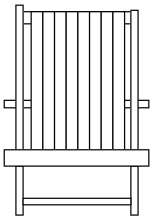	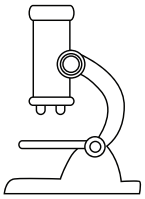	paste image

solid	liquid	gas	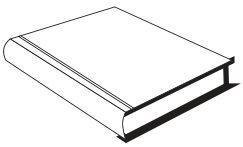	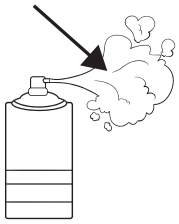	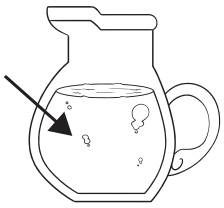

Copyright © 2020 KindergartenWorksheets.net
All Rights Reserved